# Geography

## Raging Rivers

# Erosion and Deposition

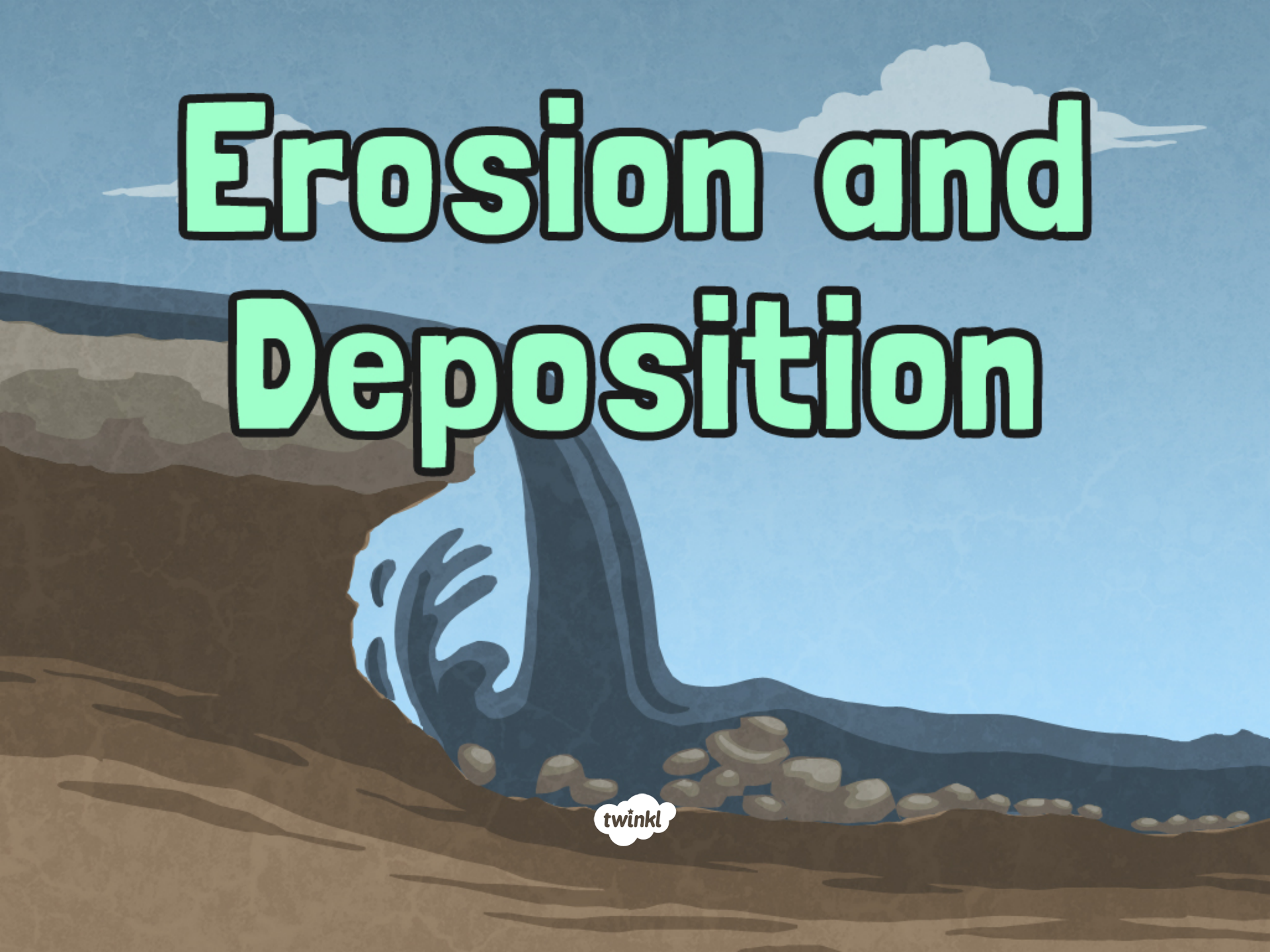

# Aim

- I can describe the key features of a river system.
- I can use atlases and maps to identify the key features of a river system.

# Success Criteria

- I can describe how water erodes a river bank.
- I can describe how deposition changes the shape of a river.
- I can tell you how meanders form.
- I can tell you how an oxbow lake forms.
- I can describe how waterfalls are formed.
- I can identify meanders on a map and photograph.
- I can identify oxbow lakes on a map and photograph.

twinkl.co.uk

# What Can You Remember?

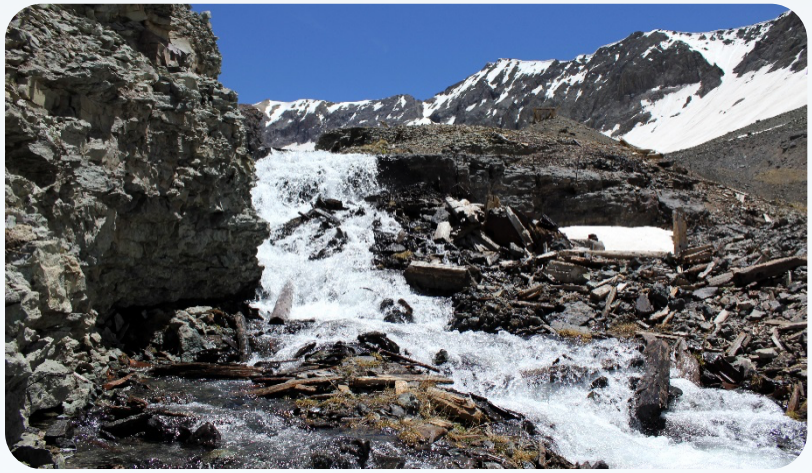

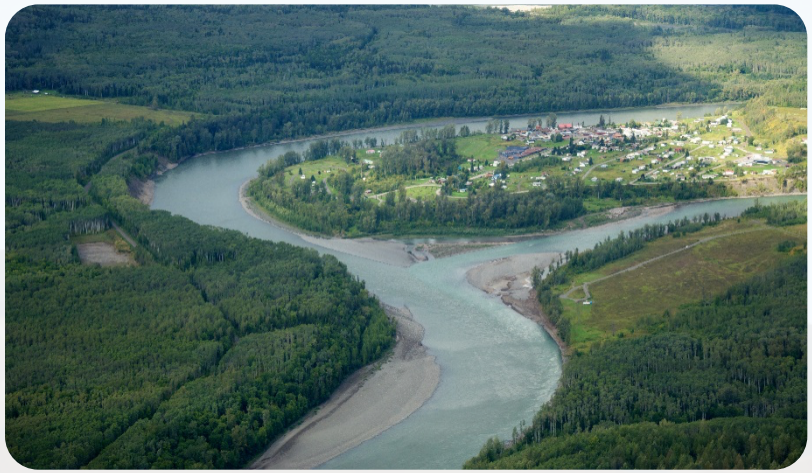

## Questions

What part of a river's course is shown?

What features can you see?

How would you describe the river?

- Speed
- Features
- Valley shape
- Channel width

Photo courtesy of Sam Beebe, Ecotrust and VSELLIS (@flickr.com) - granted under creative commons licence - attribution

twinkl.co.uk

# What Can You Remember?

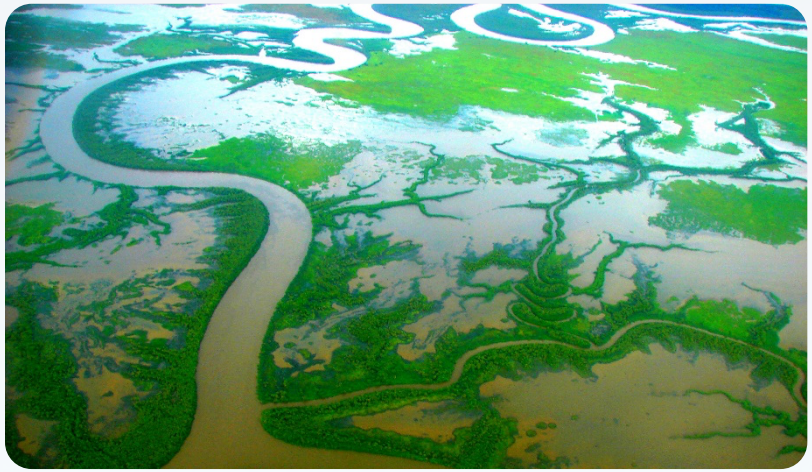

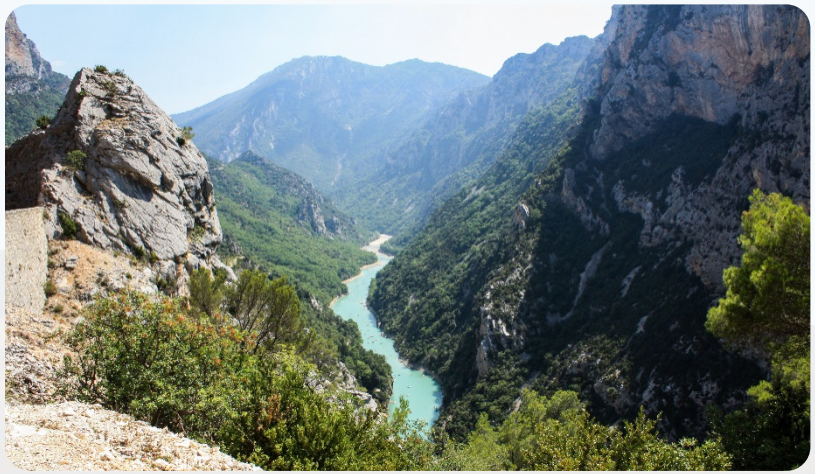

## Questions

What part of a river's course is shown?

What features can you see?

How would you describe the river?

- Speed
- Features
- Valley shape
- Channel width

Photo courtesy of Sam Beebe, Ecotrust and VSELLIS (@flickr.com) - granted under creative commons licence - attribution

twinkl.co.uk

# Erosion and Deposition

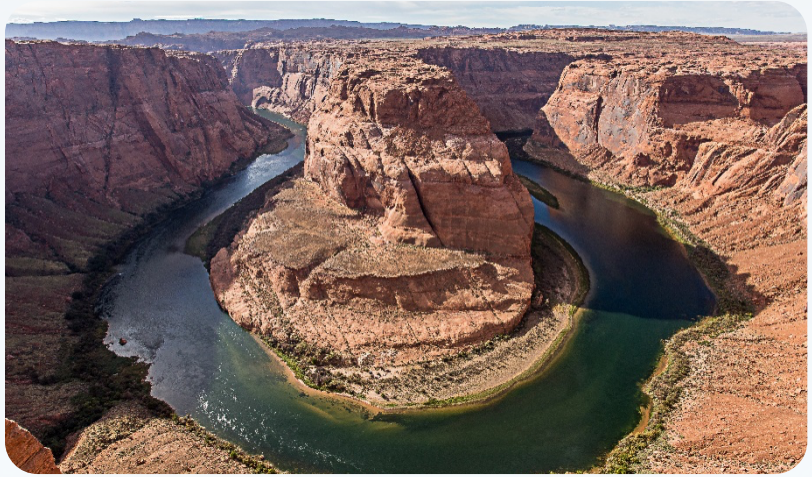

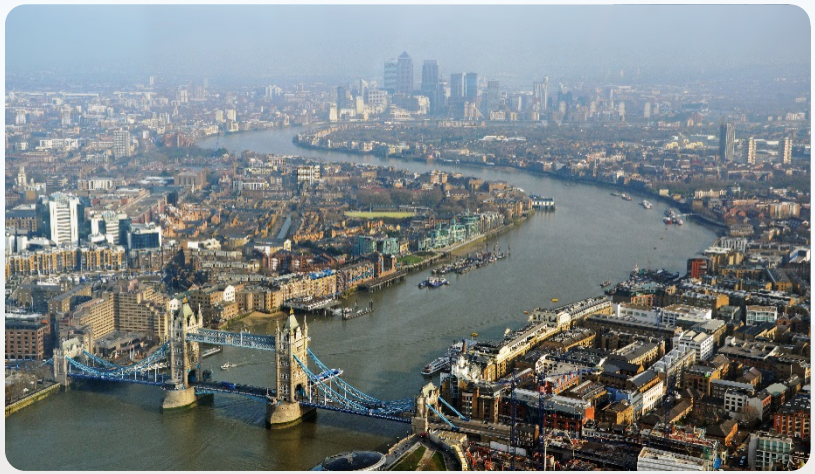

Why don't rivers travel in straight lines?

- They have to avoid obstacles as they flow downhill.
- People have altered river courses over time.

Erosion and deposition can change the shape of a river.

- What do you think erosion and deposition are?

Photo courtesy of DncnH and Andy Morffew (@flickr.com) - granted under creative commons licence - attribution

twinkl.co.uk

# Meanders

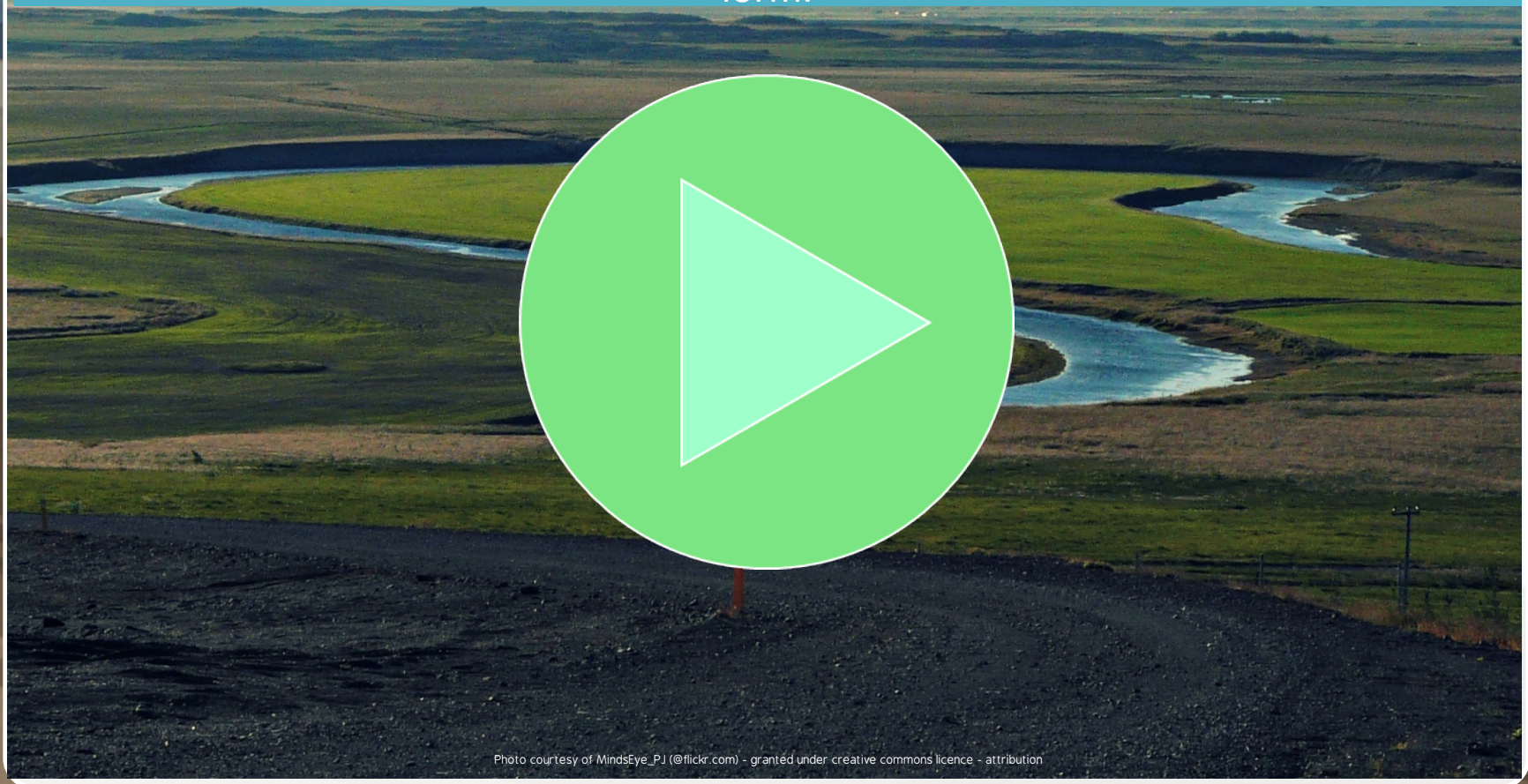

Press the play button to watch this video which explains how meanders form.

Photo courtesy of MindsEye_PJ (@flickr.com) - granted under creative commons licence - attribution

twinkl.co.uk

# Oxbow Lakes

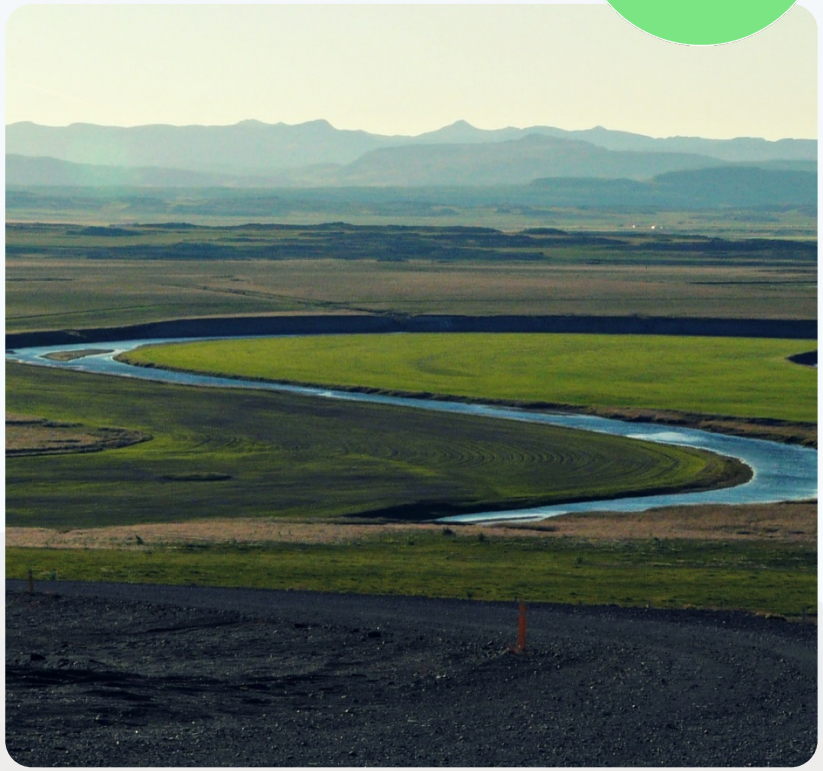

Whole Class

Watch this video which shows what happens to meanders over time:

- As meanders grow, sometimes the water can erode away so much of the river's banks that two meanders will merge together.
- When this happens, the water will take this newer, shorter route and not travel around the previous course.
- Over time, deposition of the river's load will block off the old part of the river, and an oxbow lake will form.

Photo courtesy of MindsEye_PJ (@flickr.com) - granted under creative commons licence - attribution

twinkl.co.uk

# Oxbow Lakes

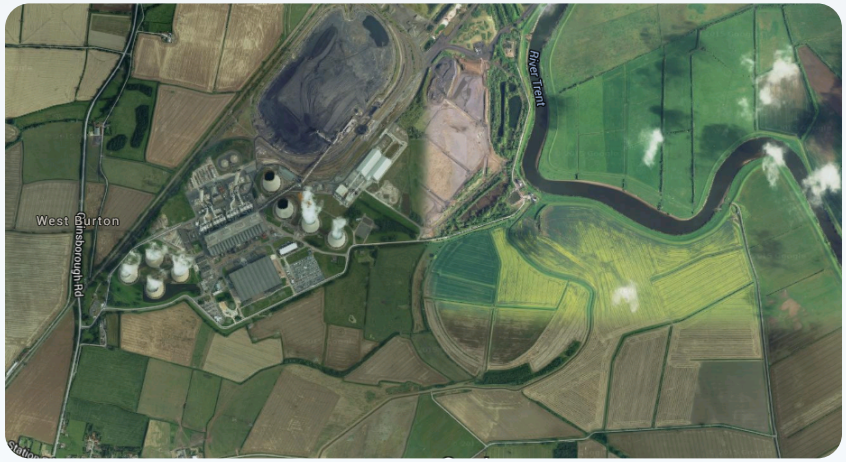

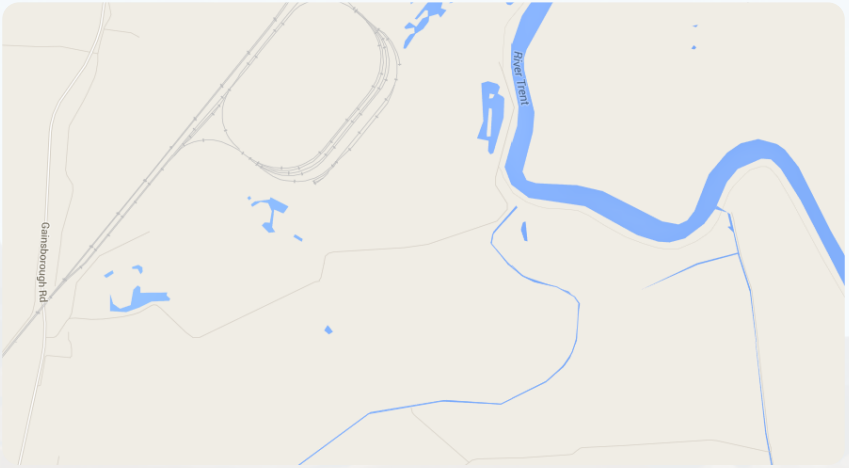

- The map and aerial photograph show the same part of the River Trent.
- Can you see the oxbow lake?
- As the river no longer supplies the lake with water, it is not shown on the map.

Maps courtesy of Map data ©2015 Google

twinkl.co.uk

# Let's Make it Real

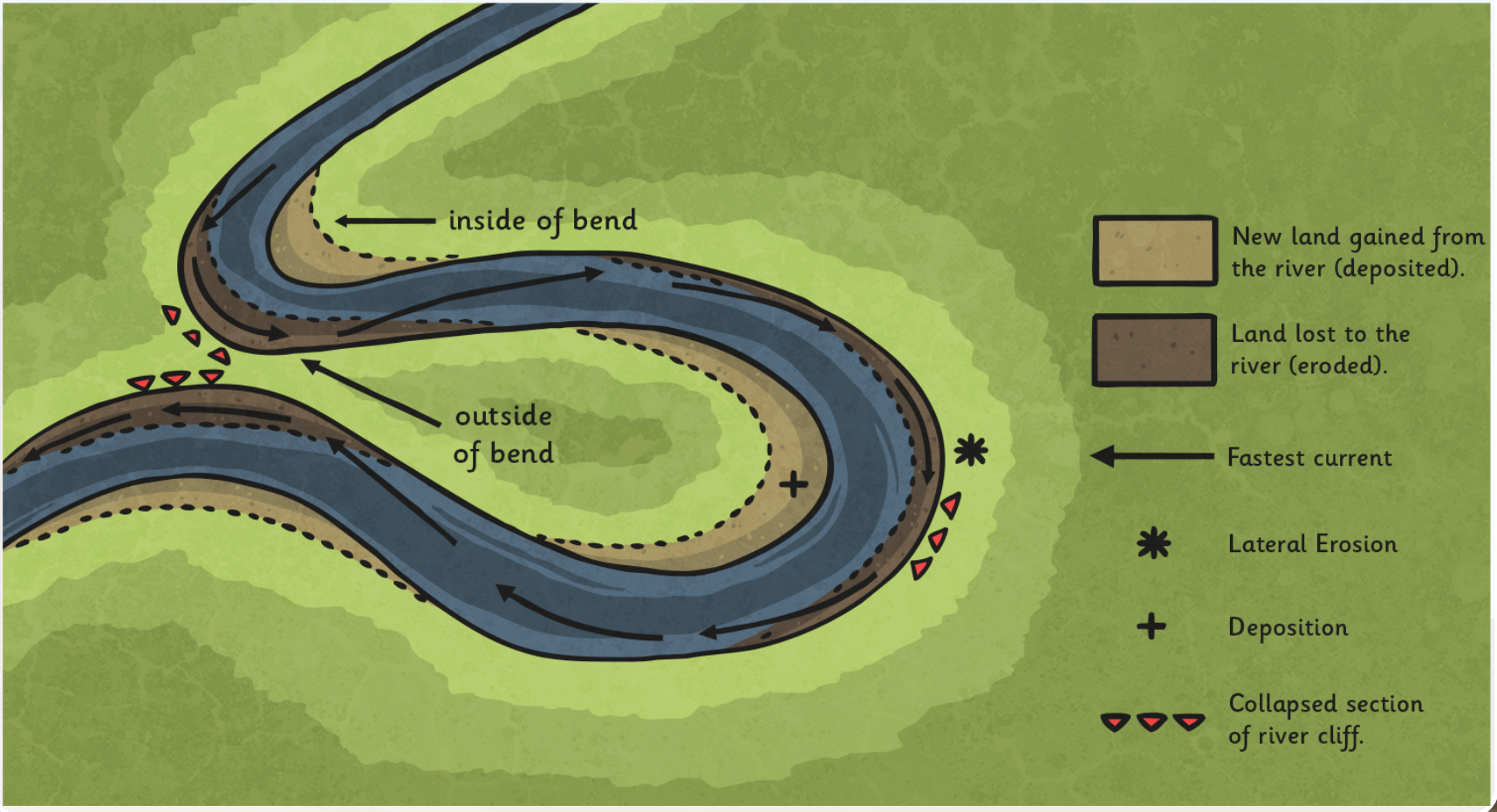

Whole Class

**What happened:** on the inside of the curve? On the outside of the curve?

twinkl.co.uk

# How Rivers Change Shape

## Activity

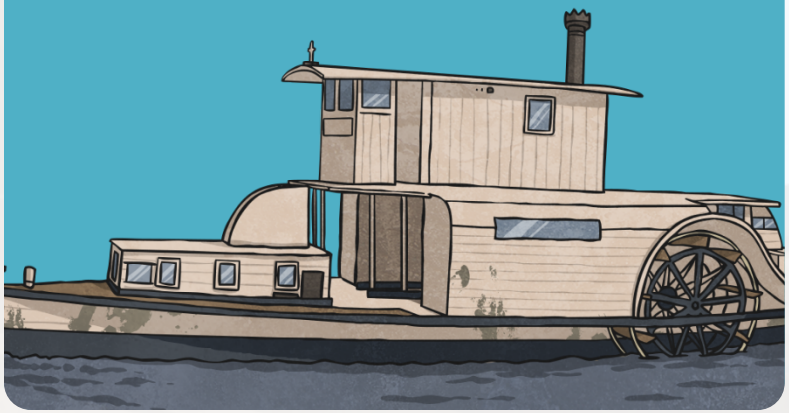

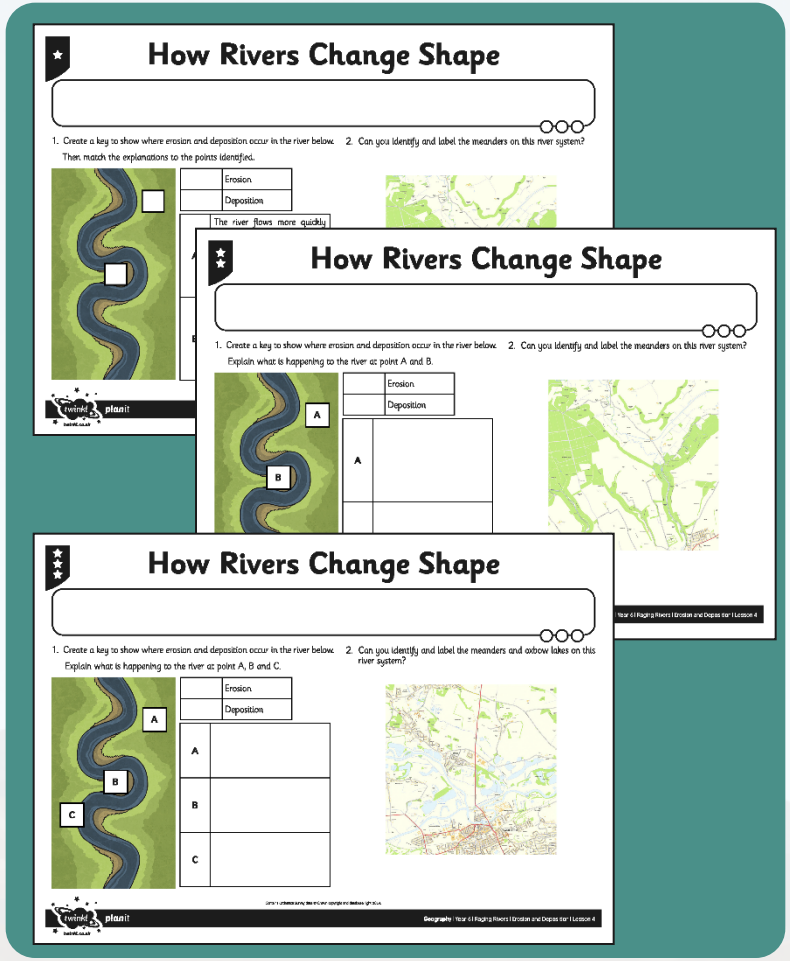

Label your river diagram to show where erosion and deposition occur on the river.

**Challenge:** Can you annotate the maps to show where meanders and oxbow lakes are formed?

twinkl.co.uk

# Waterfalls

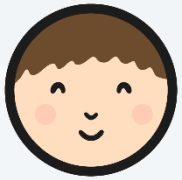

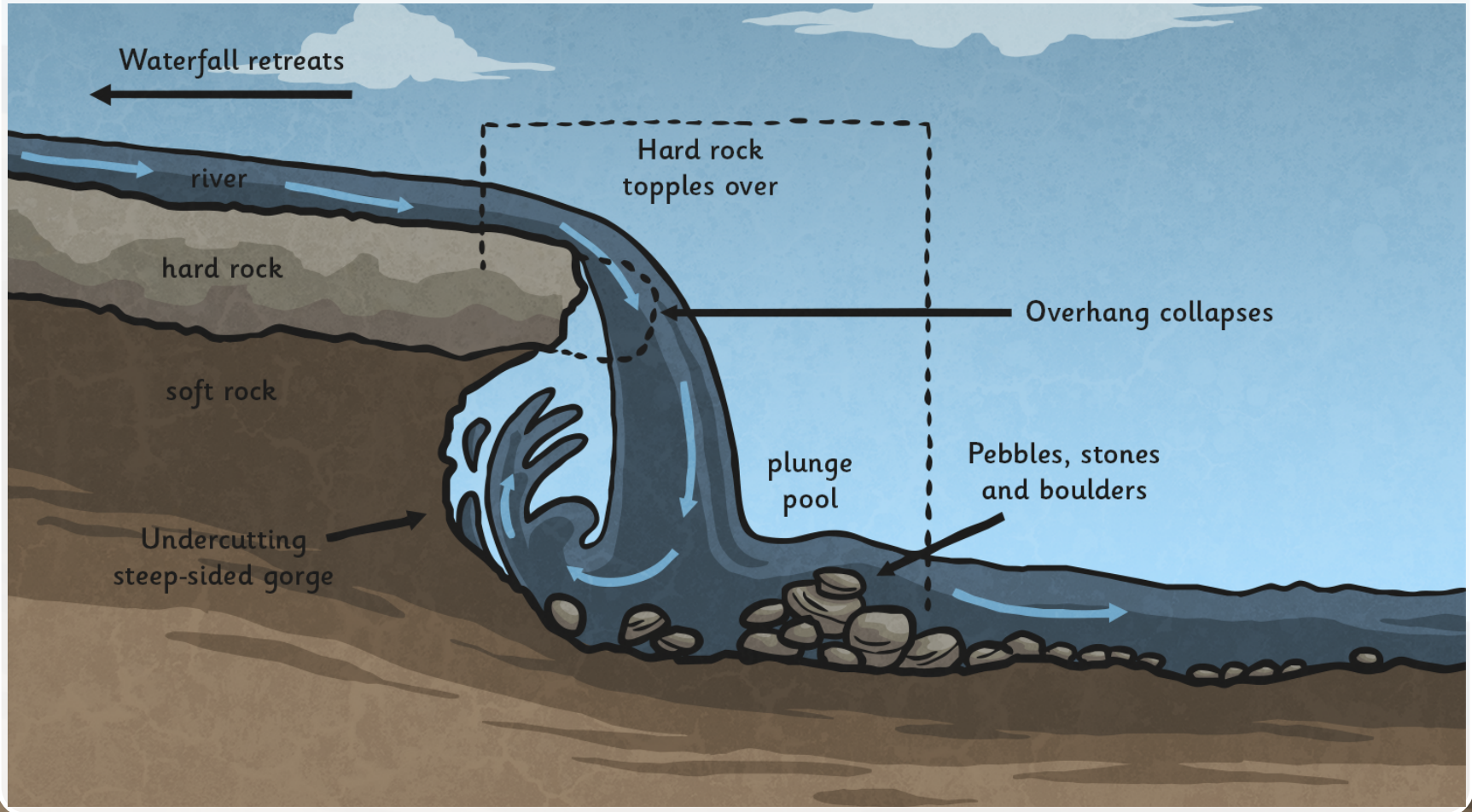

What would happen to the shape of this waterfall over time?

twinkl.co.uk

# Aim

- I can describe the key features of a river system.
- I can use atlases and maps to identify the key features of a river system.

# Success Criteria

- I can describe how water erodes a river bank.
- I can describe how deposition changes the shape of a river.
- I can tell you how meanders form.
- I can tell you how an oxbow lake forms.
- I can describe how waterfalls are formed.
- I can identify meanders on a map and photograph.
- I can identify oxbow lakes on a map and photograph.

twinkl.co.uk

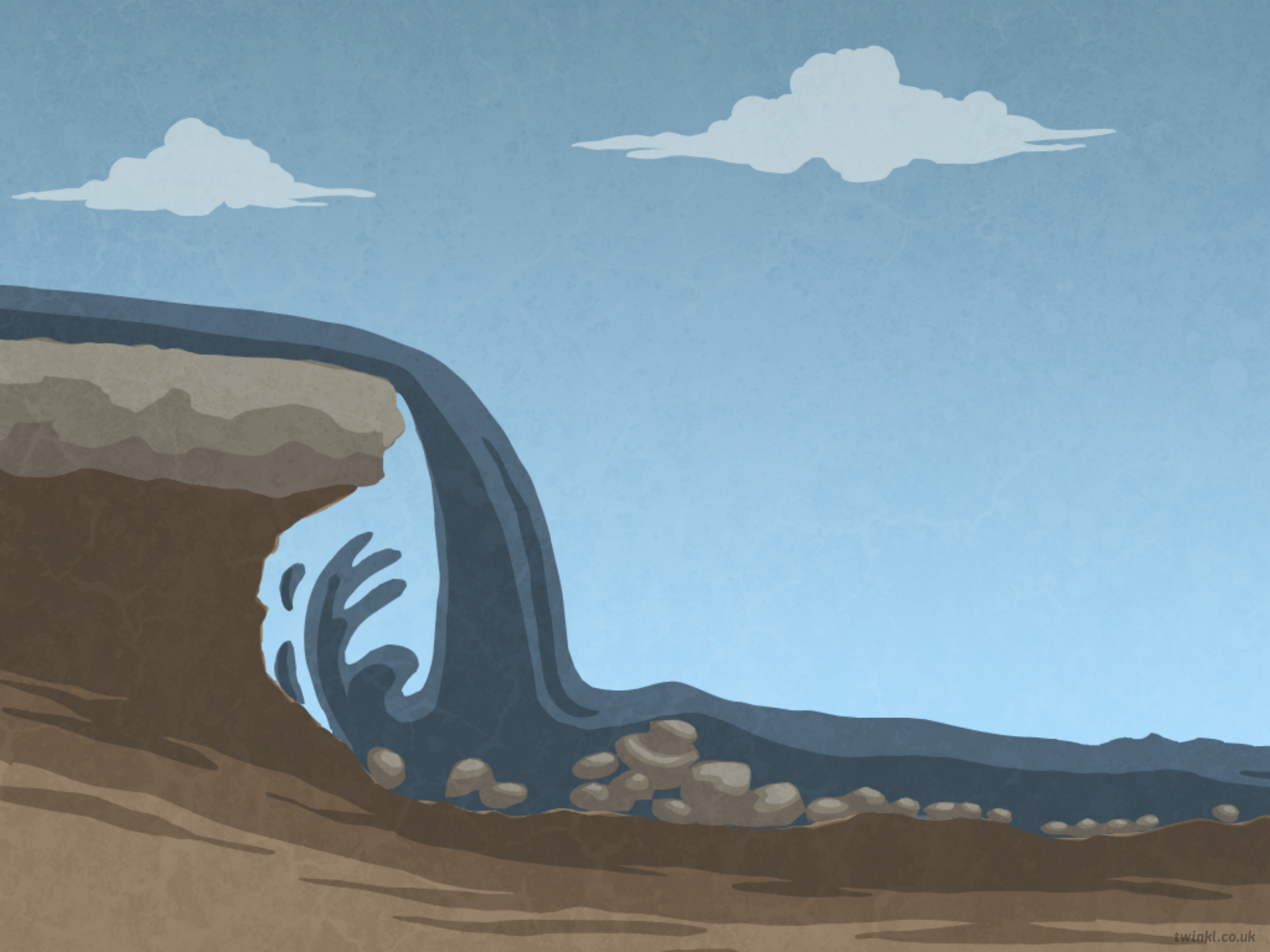
twinkl.co.uk