Describing movement and turns

1

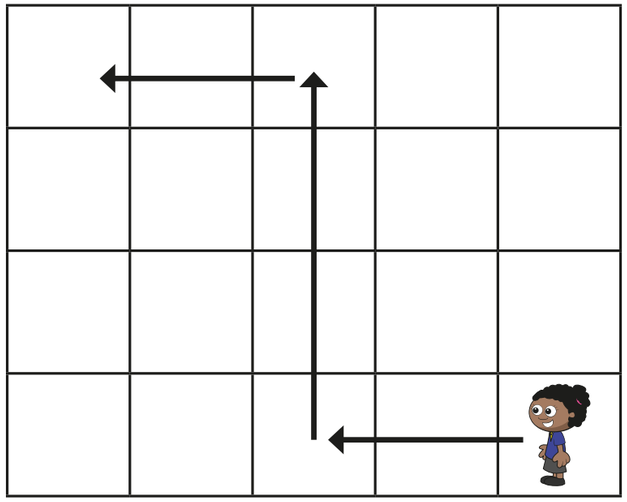

Whitney is moving around a grid.

Complete the sentences to describe Whitney's movement.

First, she walks [2] squares forwards.

Then she turns right and walks [3] squares forwards.

Then she turns left and walks [2] squares forwards.

2

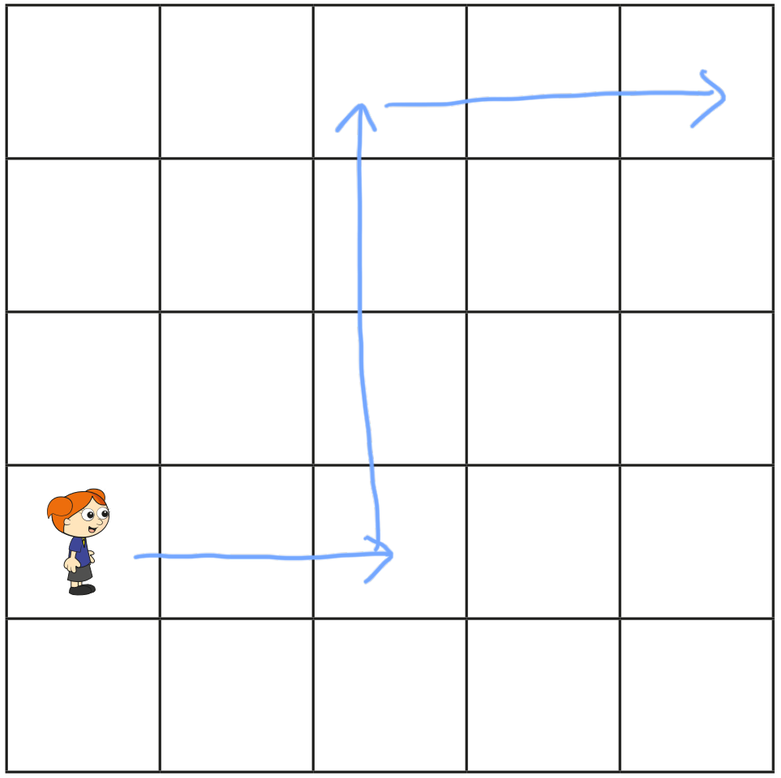

Alex is moving around a grid.

Draw arrows to show her movement.

- First, she walks 2 squares forwards.
- Then, she turns left and walks 3 squares forwards.
- Then she turns right and walks 2 squares forwards.

Could Alex have got there another way?

© White Rose Maths 2020

3

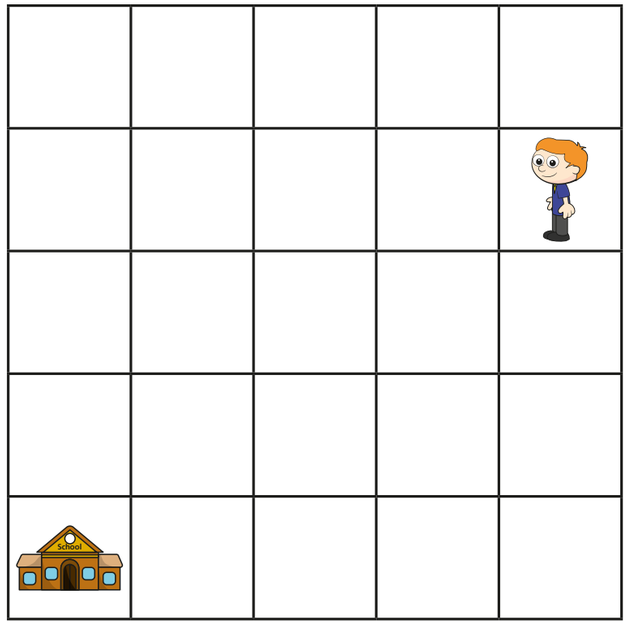

Ron is on his way to school. various answers

a) Draw arrows to show the path Ron could take to school.

b) Describe the route to a partner.
Did you choose the same route for Ron?

4 Teddy and Amir are both facing the same way.

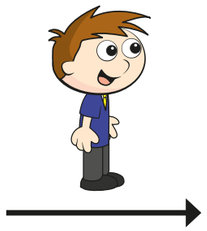

Teddy

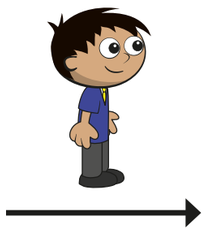

Amir

a)

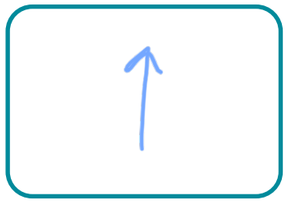

Teddy turns left.

Draw an arrow to show the way he is facing now.

b)

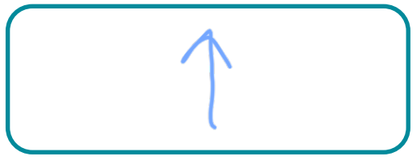

Amir turns a quarter turn anticlockwise.

Draw an arrow to show the way he is facing now.

What do you notice?

5 Rosie and Dexter are answering a question.

The sheep moves 2 squares forwards.

Where is the sheep now?

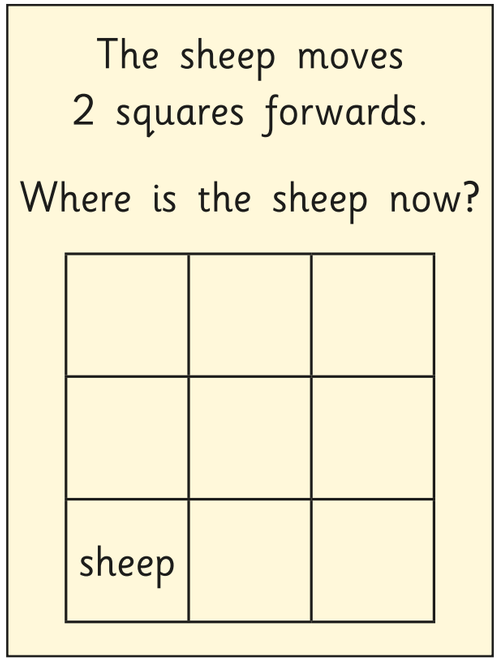

Rosie

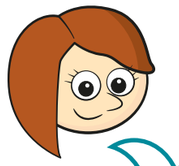

I know where the sheep is now.

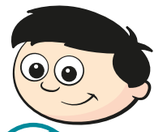

Dexter

It is impossible to answer this.

Who do you agree with? Dexter

Talk about it with a partner.

© White Rose Maths 2020